Problem Set

Complete the missing spaces in each rectangle set.

	Equivalent Expressions	
$h \div 16$		_____

	Equivalent Expressions	
$\div$		$\dfrac{m}{b - 33}$

7 divided by x	Equivalent Expressions	
$\div$		_____

	Equivalent Expressions	$2 \overline{)\, y + 13}$
$\div$		_____

©2015 Great Minds eureka-math.org
G6-M4-SE-B2-1.3.1-01.2016